Name: Date:

Teacher: Class:

Circles

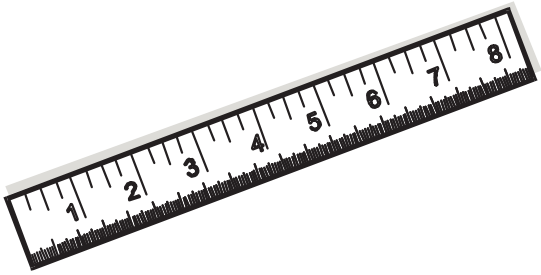

What did one elevator say to the other? I think I'm coming down with something!

Find the circumference and area.

1. _____

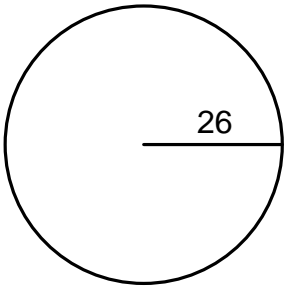

2. _____

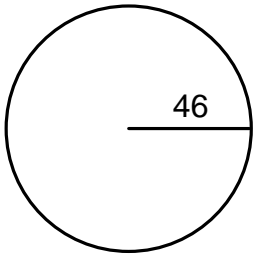

3. _____

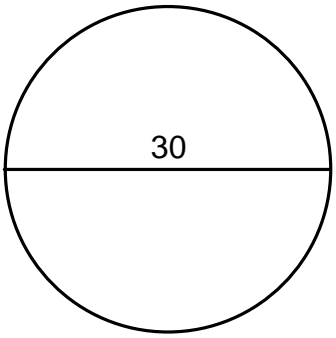

4. _____

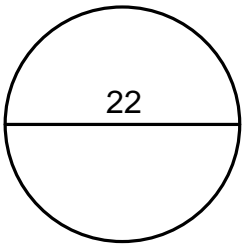

5. _____

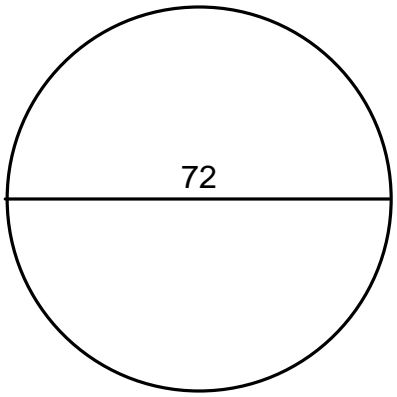

6. _____

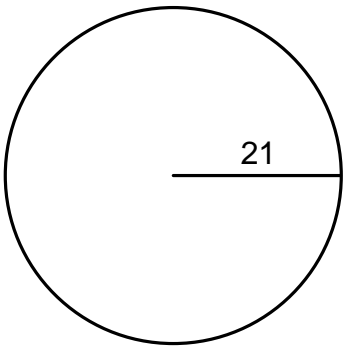

7. _____

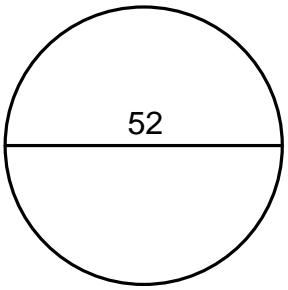

8. _____

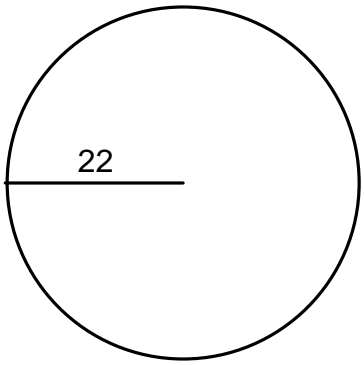

9. _____

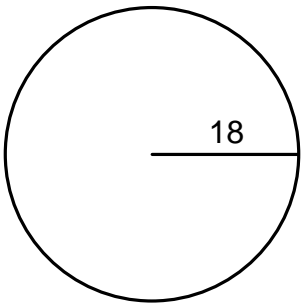

Copyright 2002 Classbrain.com, Inc.

Answer Key Date:

Teacher: Class:

Circles

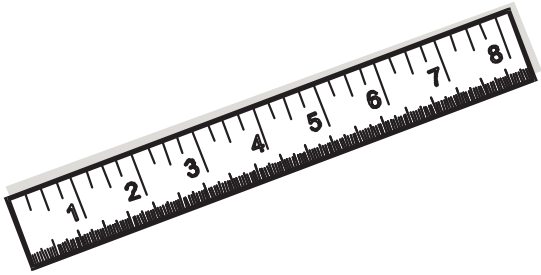

What did one elevator say to the other? I think I'm coming down with something!

Find the circumference and area.

1.

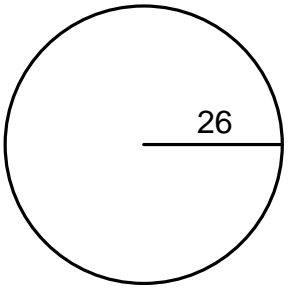

C=163.28 A=2,122.64

2.

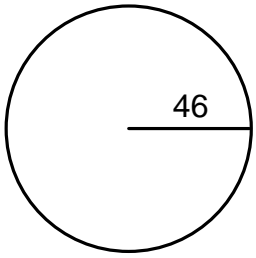

C=288.88 A=6,644.24

3.

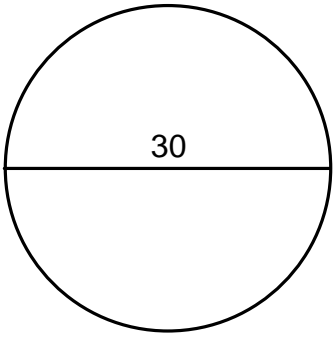

C=94.2 A=706.5

4.

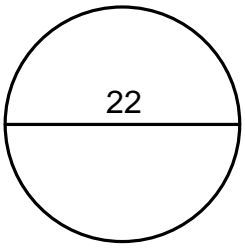

C=69.08 A=379.94

5.

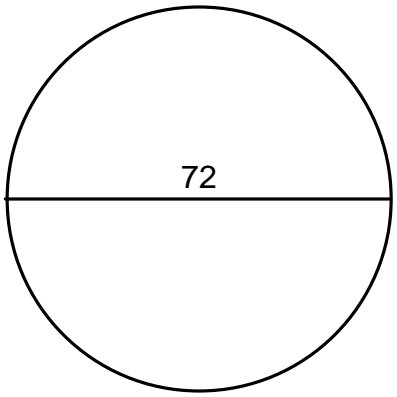

C=226.08 A=4,069.44

6.

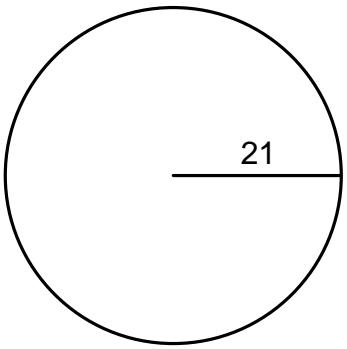

C=131.88 A=1,384.74

7.

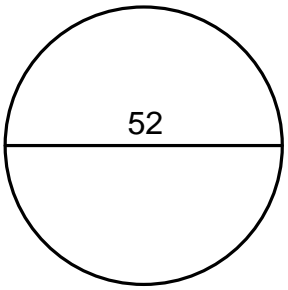

C=163.28 A=2,122.64

8.

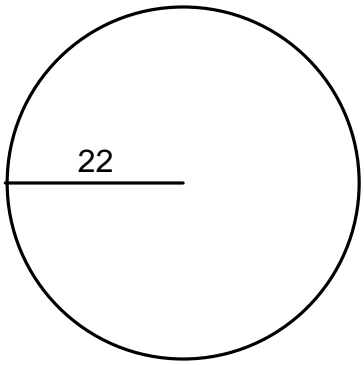

C=138.16 A=1,519.76

9.

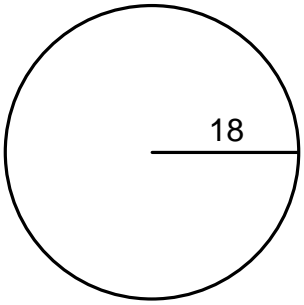

C=113.04 A=1,017.36

Copyright 2002 Classbrain.com, Inc.